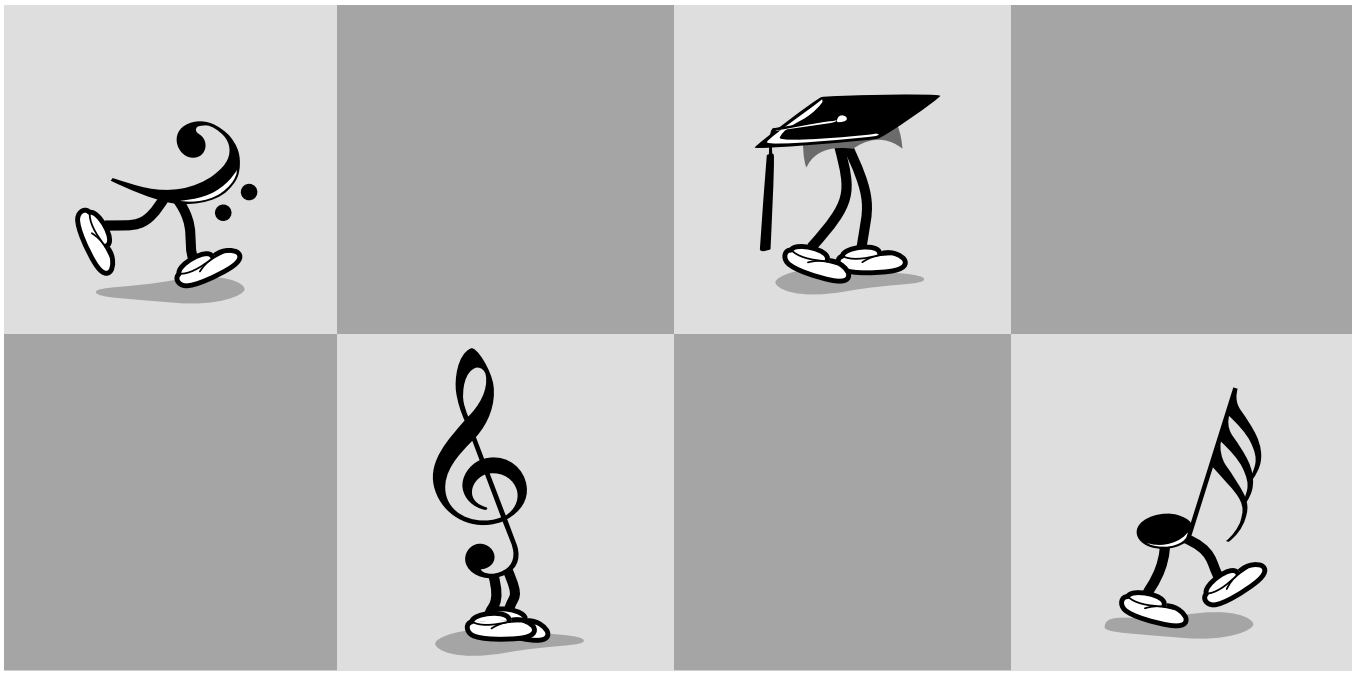

How To ~~Pass~~ BLITZ!
Grade 1 Theory
Supplementary Booklet

(a.k.a The World's LONGEST Revision Sheet Ever)

Total Marks Available:197

Copyright 2003 Samantha Coates

1.

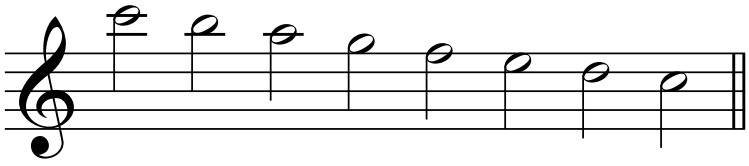

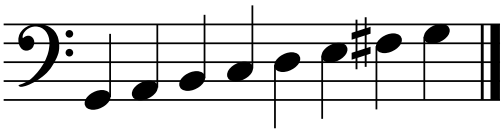

Name the key of the following scales /2

_____ _____

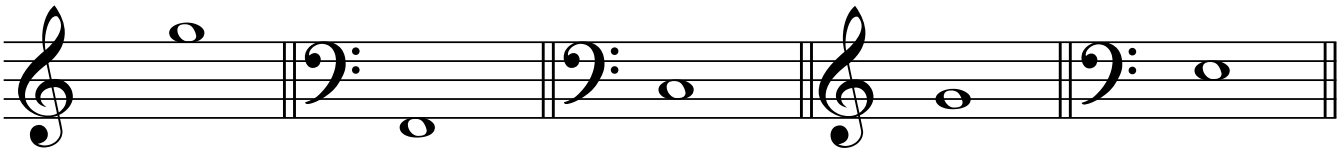

Write these intervals above the given tonic notes /5

3rd 4th Unison 6th 8ve

3. Write in the scale degrees for the following melody /9

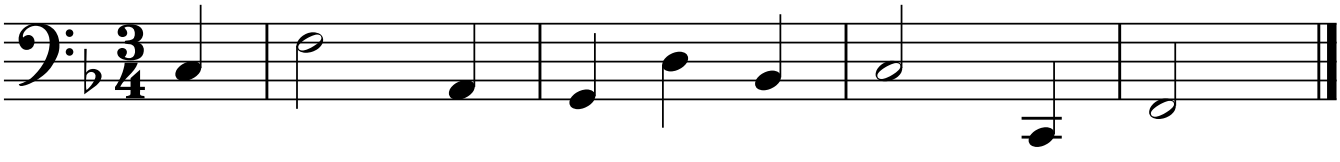

.....

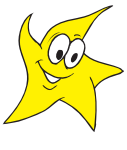

★Now transpose it down to C major here!★ /10

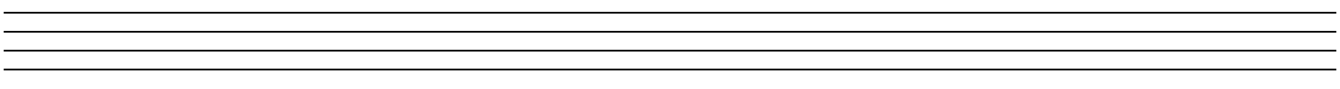

4.

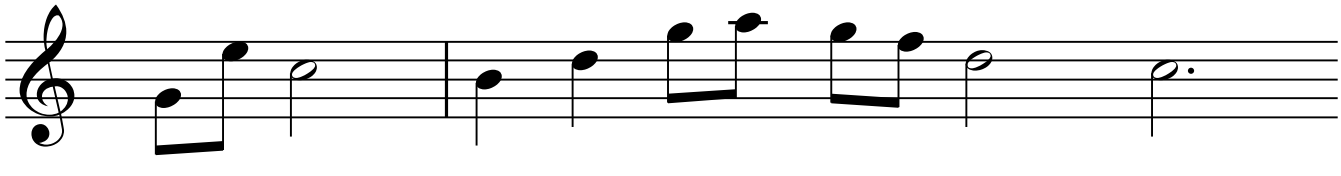

Add the missing bar lines and a time signature to this melody /4

(Extra question: What key is it in? _____)

/1

5. Give the English meaning of 'accelerando' _____

6.

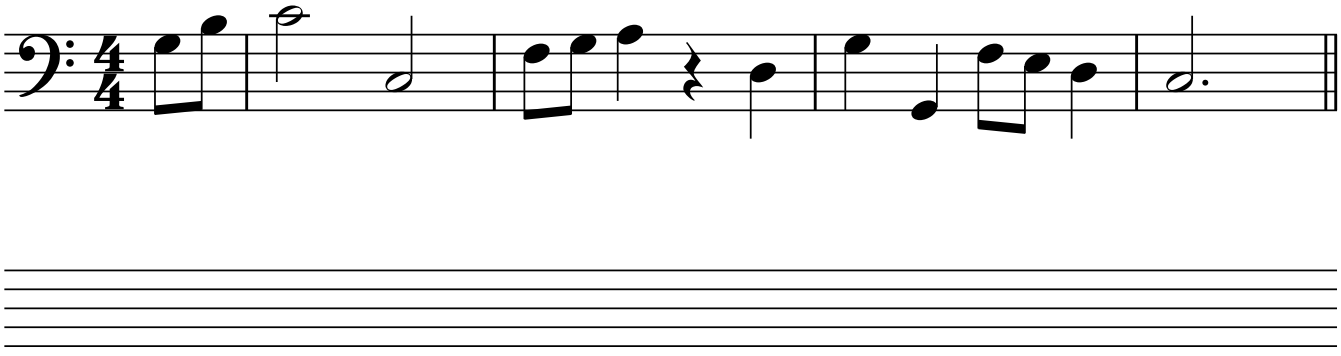

Transpose this melody down to G major. Write the new key signature. /10

7.

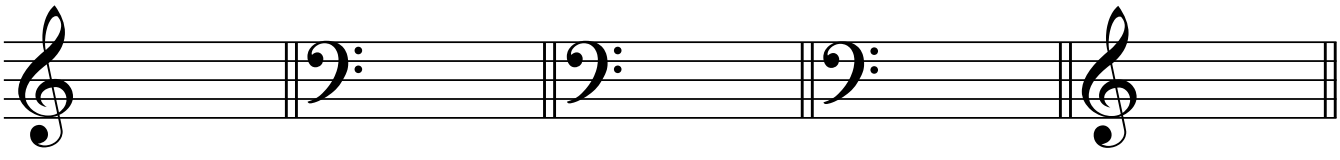

Write the following tonic triads with their key signatures /10

F major C major G major F major G major

8.

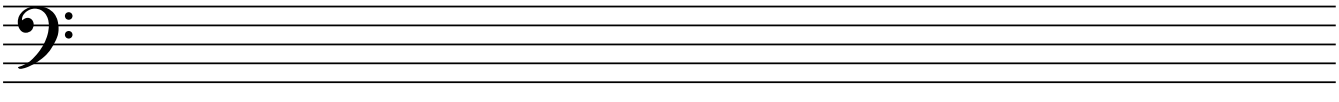

Write the key signature of F major. Then write that scale: /6

- ★ for one octave going down
- ★ in crotchets
- ★ mark the semitones
- ★ complete the scale with a double bar line

9.

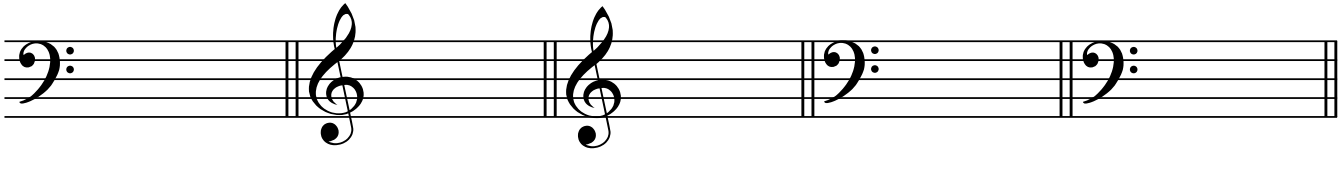

Write the following notes as crotchets /11

E flat A B sharp D natural Middle C

10.

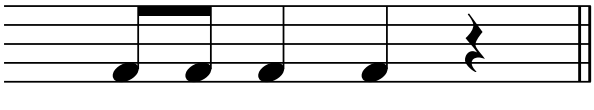

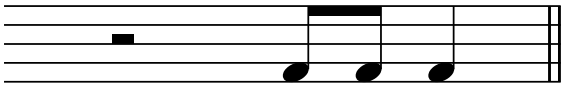

Add time signatures to these bars: /2

12.

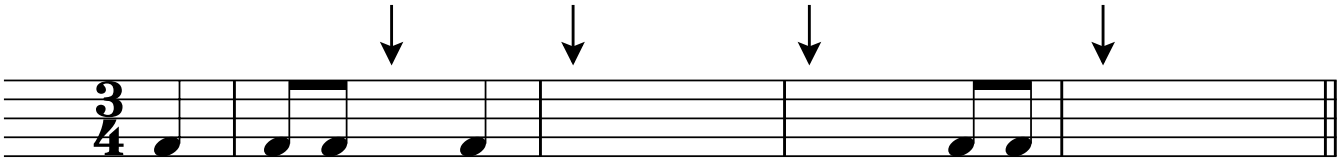

Add one note at each place marked with an arrow /4

13.

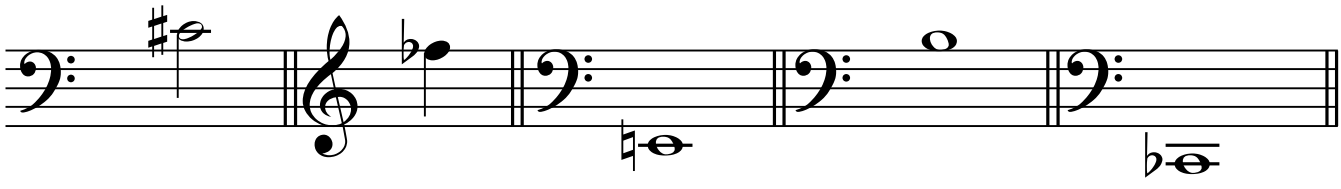

Name these notes /5

_____ _____ _____ _____ _____

14.

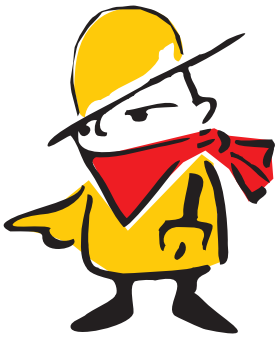

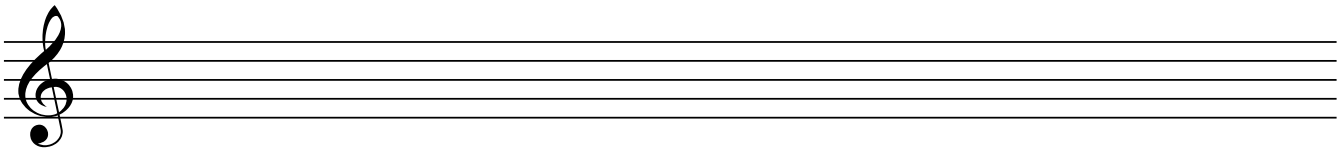

Write the scale with the key signature of one sharp /8

- ★ for one octave going up
- ★ use accidentals - not the key signature
- ★ use minims
- ★ mark the tones
- ★ complete the scale with a double bar line

15. Write the English equivalent for the following terms: /4

adagio _____ ritenuto _____

crescendo _____ a tempo _____

16. Write the following notes as directed /9

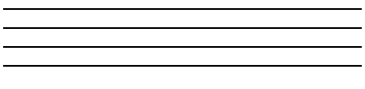

G flat on a line in the treble clef

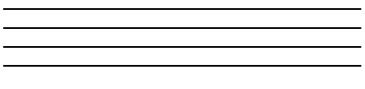

F in a space in the treble clef

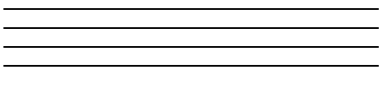

C sharp above the stave in the bass clef

17.

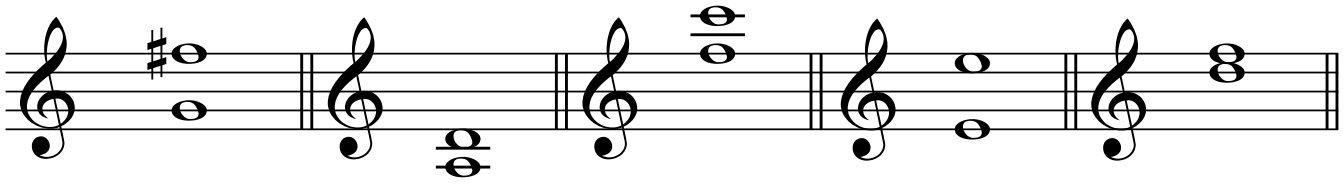

Name these intervals by number only /5

_____ _____ _____ _____ _____

18.

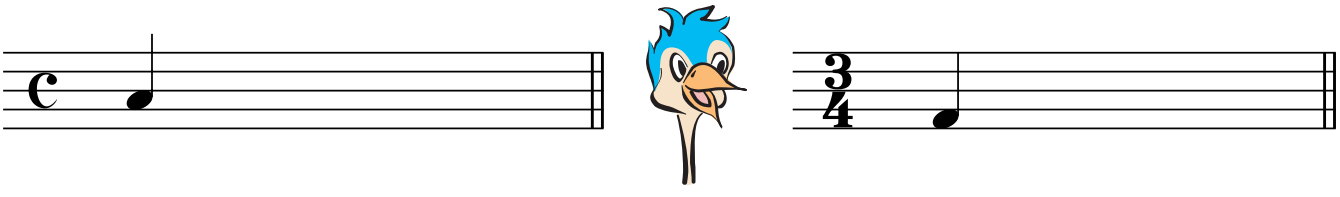

Complete the following bars with quavers correctly grouped /4

19.

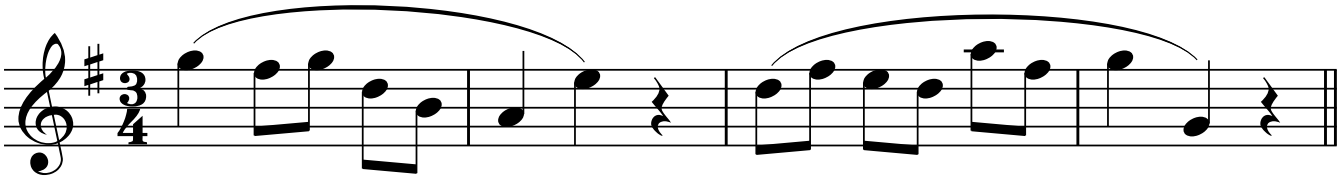

Name the key of the melody below: _____ /1

Now transpose it down to F major! /10

20. Write one of your folk songs here: (Did you really think there wouldn't be a question on this???) /8

21.

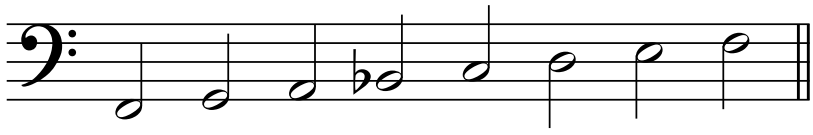

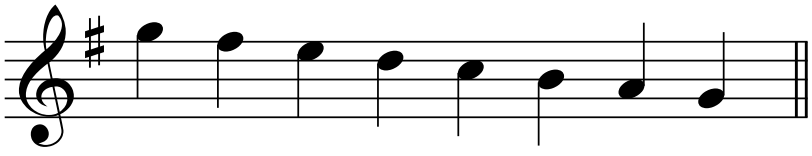

Name the scale and mark the semitones in the following: /2

Scale: _____

Scale: _____

22. What is the capital of Brazil? (hee hee just kidding)

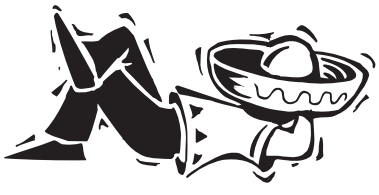

23.

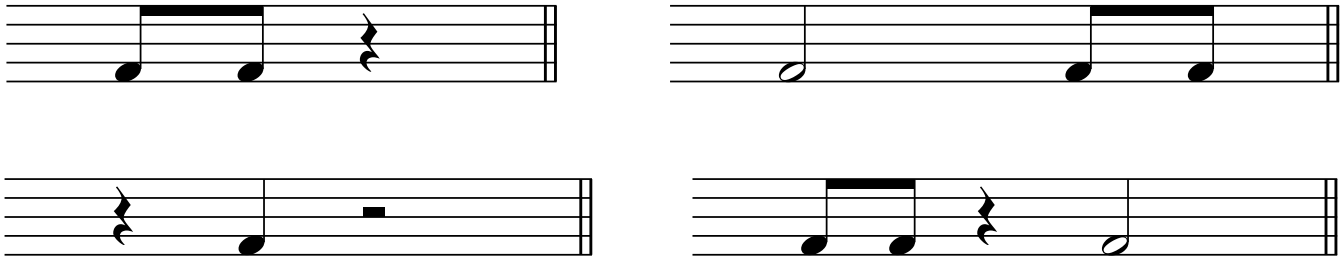

Add a time signature to these bars /4

24.

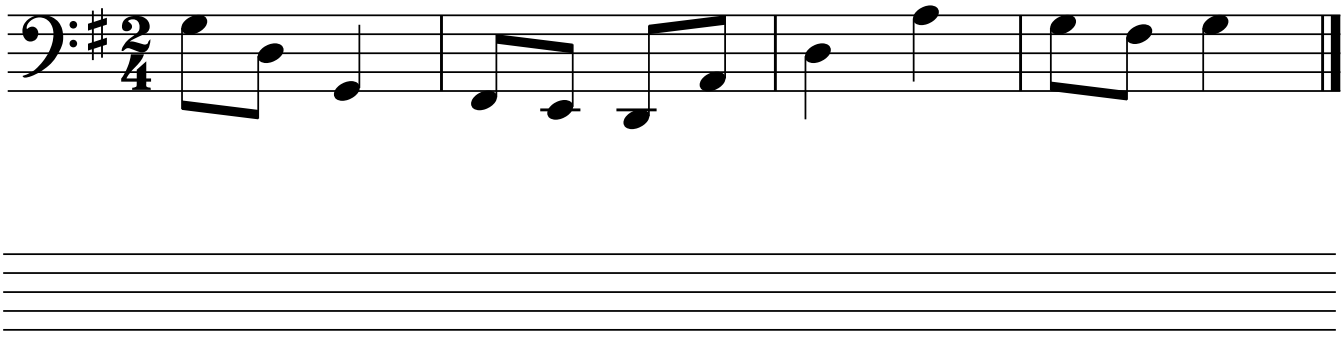

Transpose this melody up to C major /10

25.

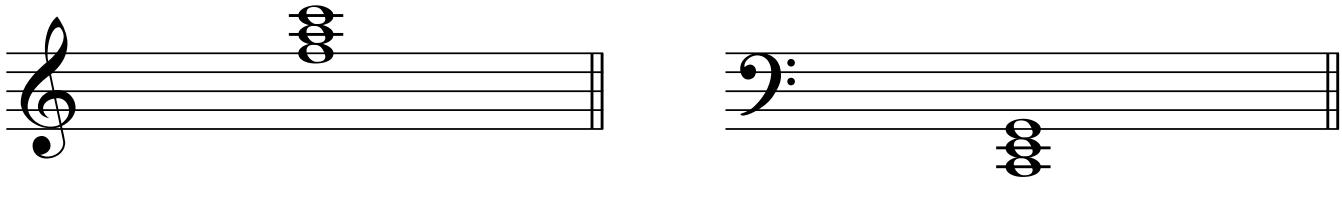

Name these tonic triads /4

_____ _____

26.

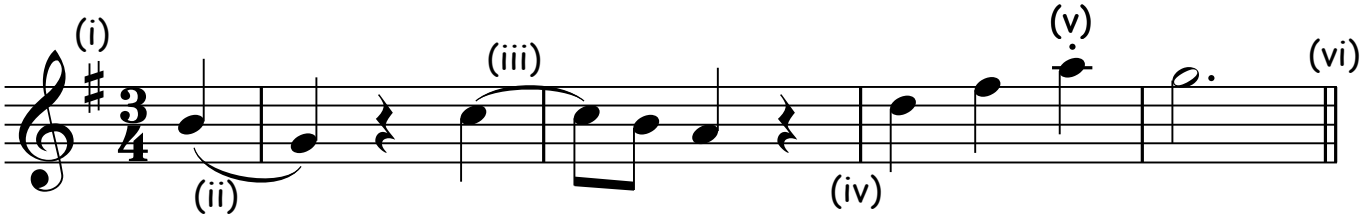

Name the signs as they are labelled (i) to (vi) in this melody: /6

i) ..... iv) .....

ii) ..... v) .....

iii) ..... vi) .....

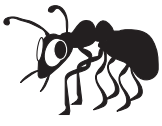

27.

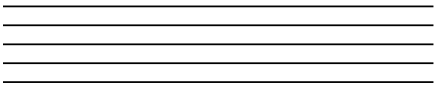

Draw a treble clef and the tonic triad of F major /4

28.

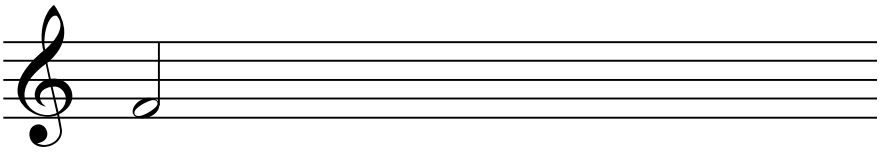

Write the scale starting on the given note /5

- ★ for one octave going up
- ★ add accidentals
- ★ mark the tones
- ★ add a double bar line

29. How is "rit" different from "riten"? _____ /4

_____

_____

30. What is the difference between a slur and a tie? _____ /4

_____

_____

31.

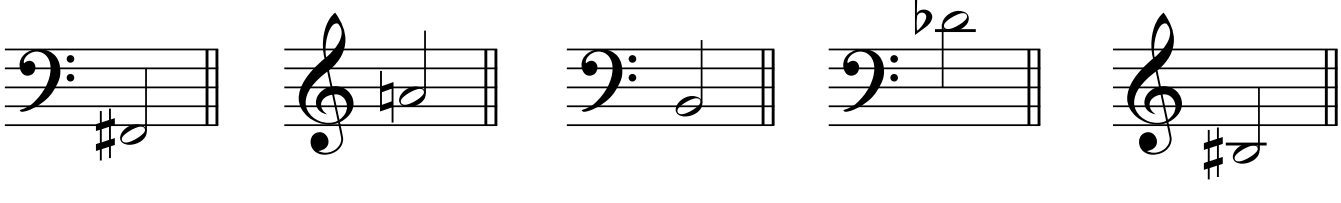

Name these notes /10

_____ _____ _____ _____ _____

32.

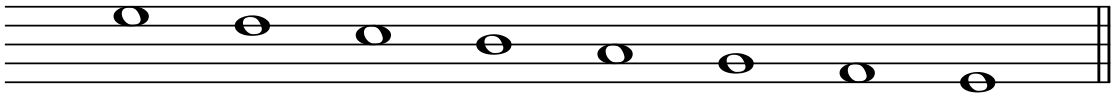

Add a clef and any accidentals needed to make this a G major scale /5

★Now make all the notes into crotchets and mark the semitones!★

33.

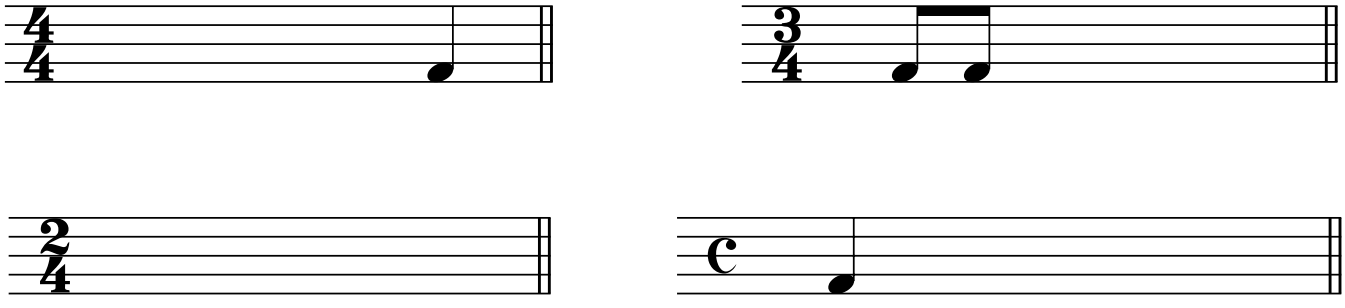

Complete the following bars with a rest or rests in the correct order /4

34.

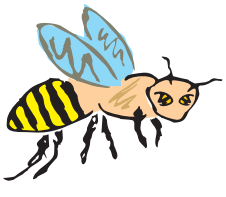

To the melody below, add the following things: /7

- ★ A word to show it should be played very fast
- ★ A sign to show the quavers in bar 2 are short and detached
- ★ A sign to show the melody begins softly
- ★ A sign to show bars 3 and 4 become gradually louder
- ★ A sign to show the last four notes are to be played smoothly

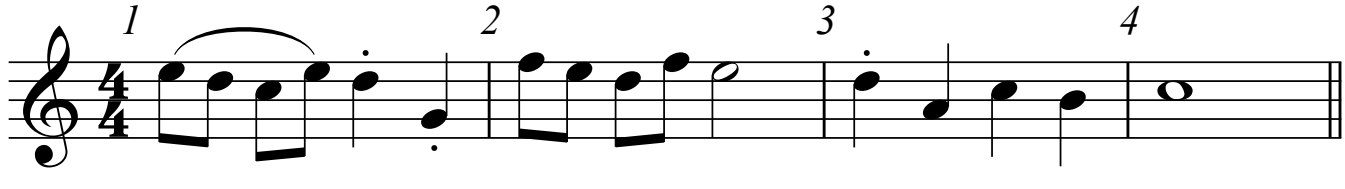

★Now write the scale degree numbers under the notes!★

35. Who wrote Beethoven's 5th Symphony? (kidding again but you should be able to work this one out!)

Final Score: /197